Maths Monday: Monday 27th April 2020. Good morning, can you complete these problems using appropriate methods? Print or copy out the questions.

Q1.

23 + 12 = ☐

Q2.

18 − 8 = ☐

Q3.

5 + 10 + 5 = ☐

Q4.

10 + 20 = ☐

Q5.

54 − 8 = ☐

Q6.

39 − 20 = ☐

Q7.

68 + 12 = ☐

Q8.

100 − 10 = ☐

Q9.

54 − 20 = ☐

Q10.

3 + 30 + 3 = ☐

Q11.

☐ + 8 = 12

Q12.

Write the next number sentence in the pattern.

1 + 2 + 3 = 6

2 + 3 + 4 = 9

3 + 4 + 5 = 12

4 + 5 + 6 = 15

☐ + ☐ + ☐ = ☐

Q13.

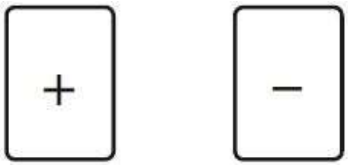

Here are two cards.

Choose a card to make each calculation correct. One is done for you.

4 [+] 1 = 5

23 [ ] 1 = 22

40 [ ] 1 = 39

19 [ ] 1 = 20

Q14.

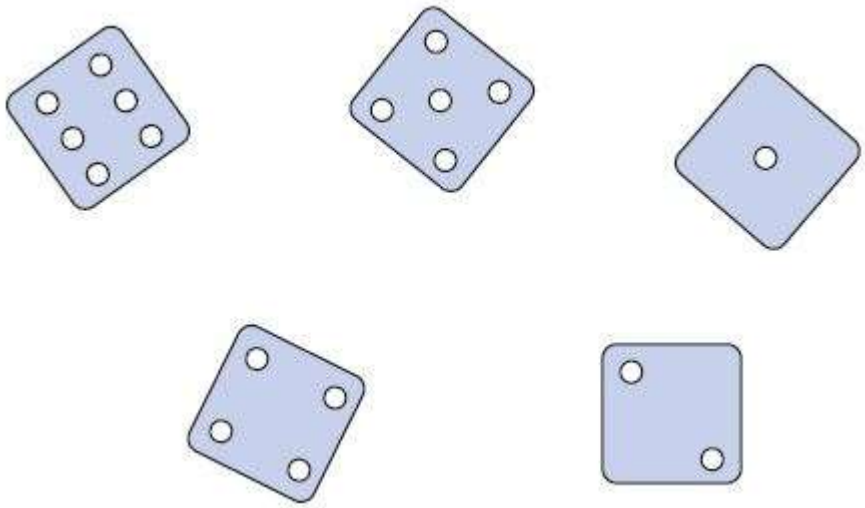

Circle the **three** dice that add up to **13**

Q15.

Look at the numbers in this addition.

[9] + [5] = [14]

Use the **same numbers** to make these correct.

$\square - \square = 9$

$\square - 9 = \square$